Revision worksheet

Name: _____

Grade: I

Subject: Maths

I. Write whether the following is true or false.

1.

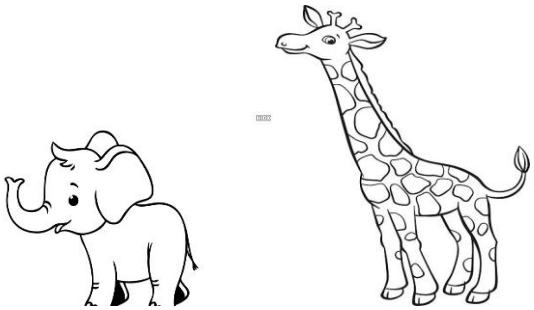

The giraffe is shorter than the elephant. _____

2.

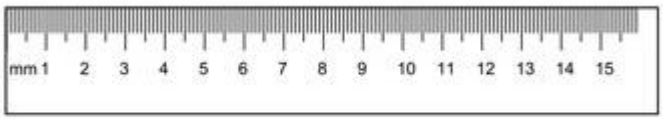

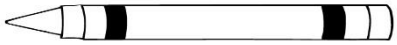

The ruler is longer than the crayon. _____

3.

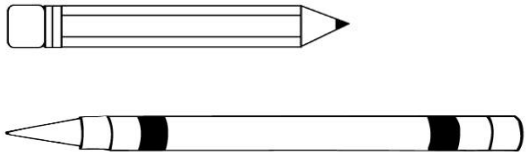

Pencil and crayon are equal in length. _____

II. **Answer the following.**

1.

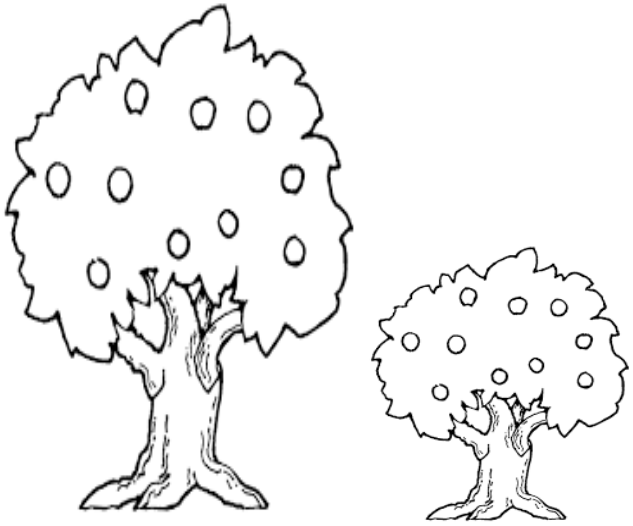

Colour the tallest and circle the shortest tree.

2.

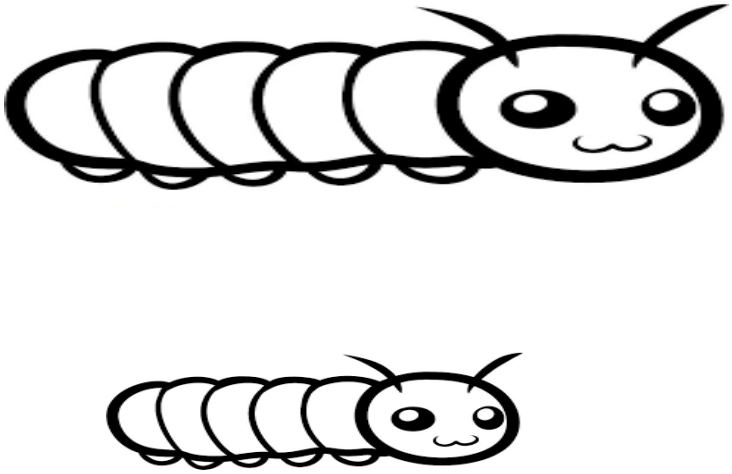

Colour the longest circle the shortest.

III. Arrange the objects shown in the images in order from the longest to the shortest.

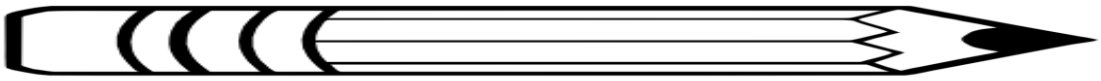

Pencil

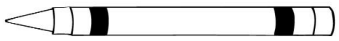

Crayon

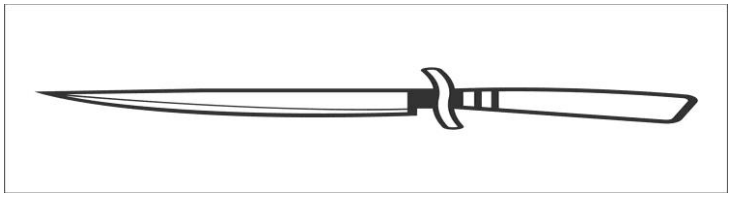

Knife
